TRƯỜNG MẦM NON HỒNG TIẾN

KHỐI MẪU GIÁO LỚN

PHIẾU TRÒ CHƠI HỌC TẬP

Họ và tên bé: ……...

Lớp:…….

1. Bé hãy đếm số lượng của các nhóm và điền số thích hợp vào ô trống nhé.

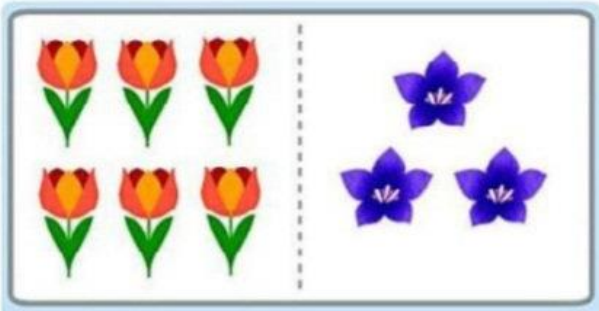

6 + 3 = ☐

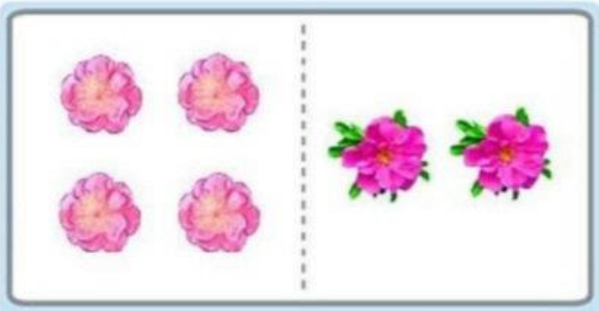

4 + 2 = ☐

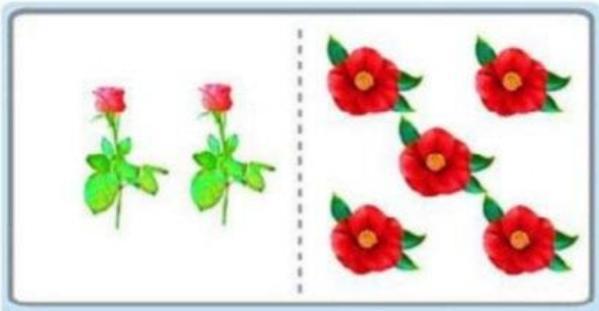

2 + 5 = ☐

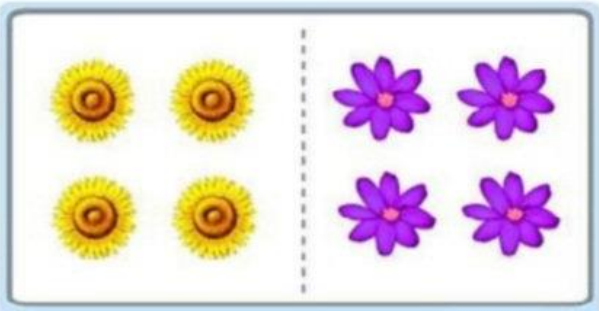

4 + 4 = ☐

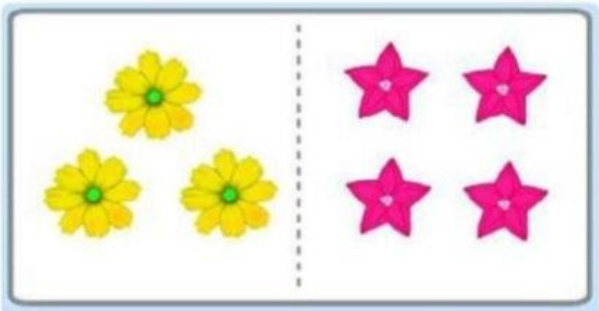

3 + 4 = ☐

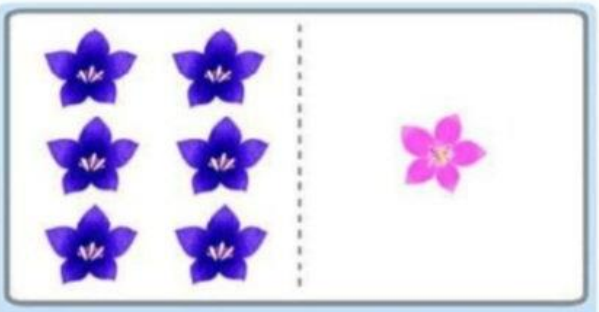

6 + 1 = ☐

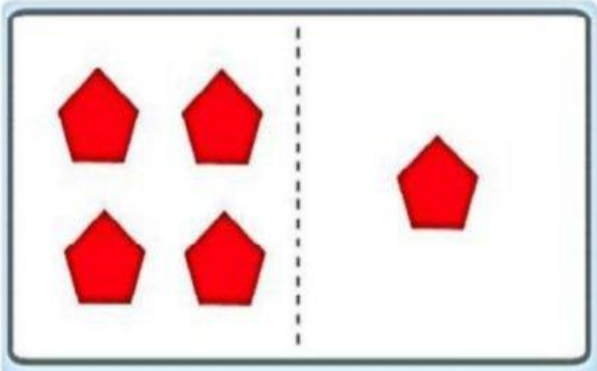

4 + 1 = ☐

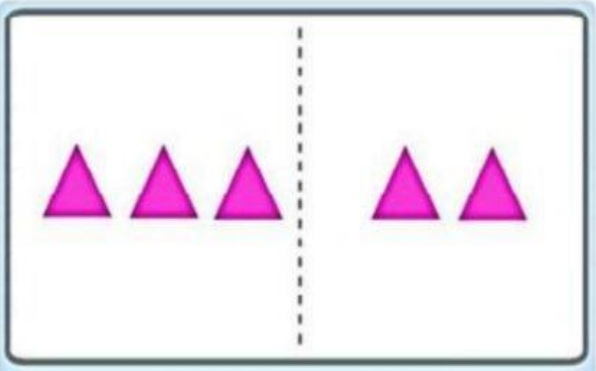

3 + 2 = ☐

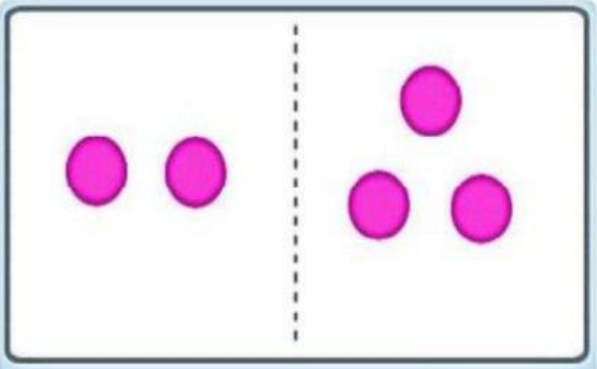

2 + 3 = ☐

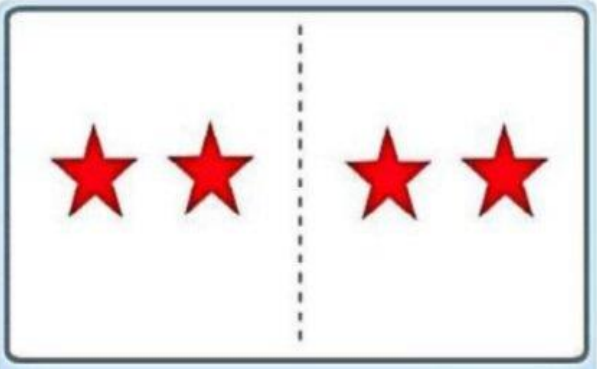

2 + 2 = ☐

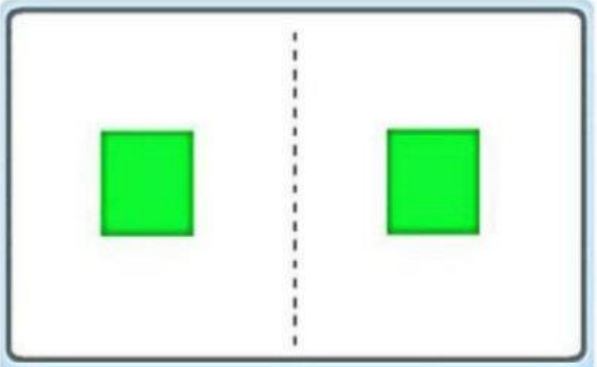

1 + 1 = ☐

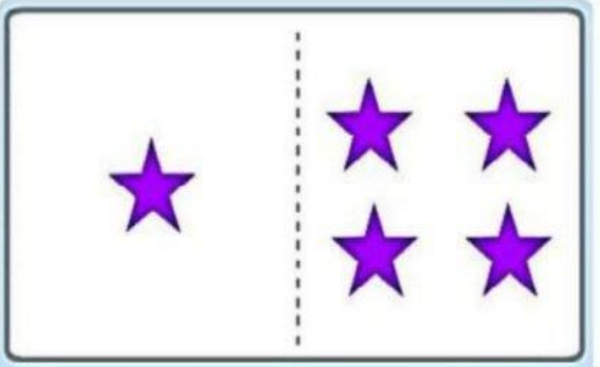

1 + 4 = ☐

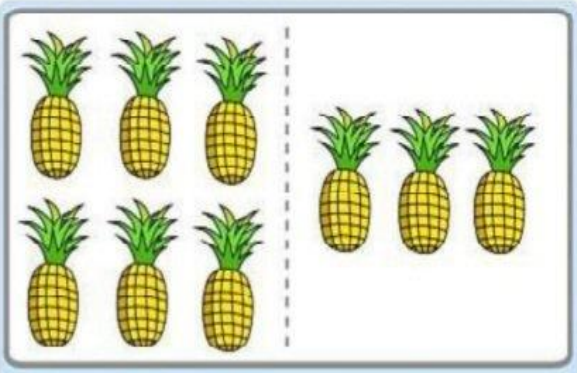

6 + 3 = ☐

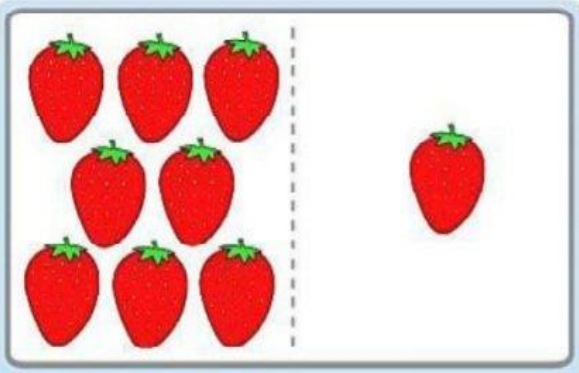

8 + 1 = ☐

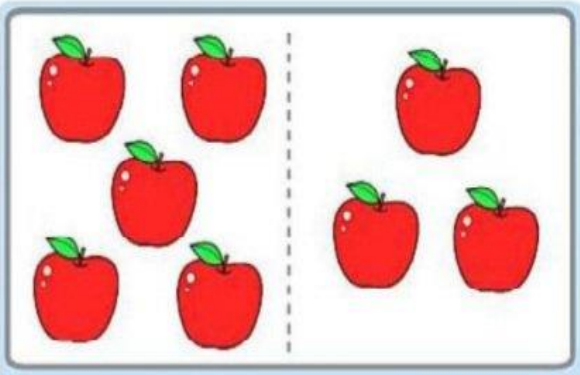

5 + 3 = ☐

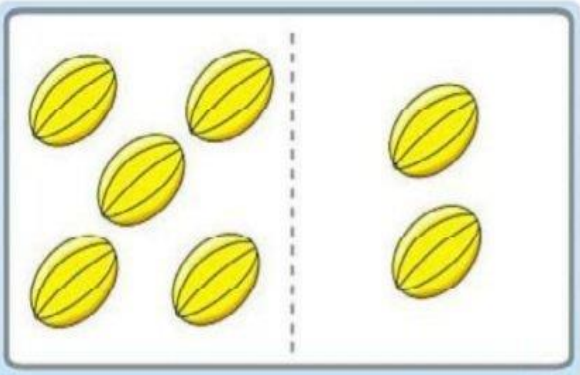

5 + 2 = ☐

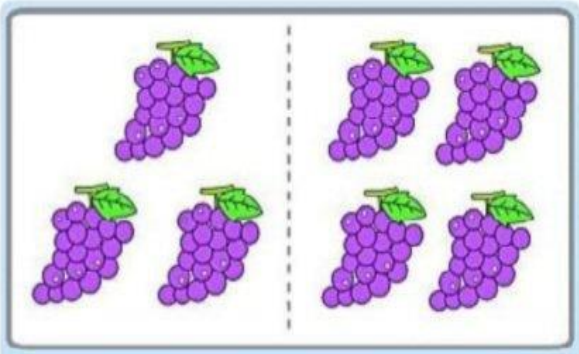

3 + 4 = ☐

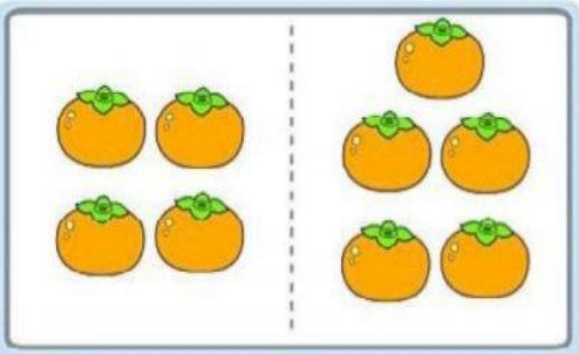

4 + 5 = ☐

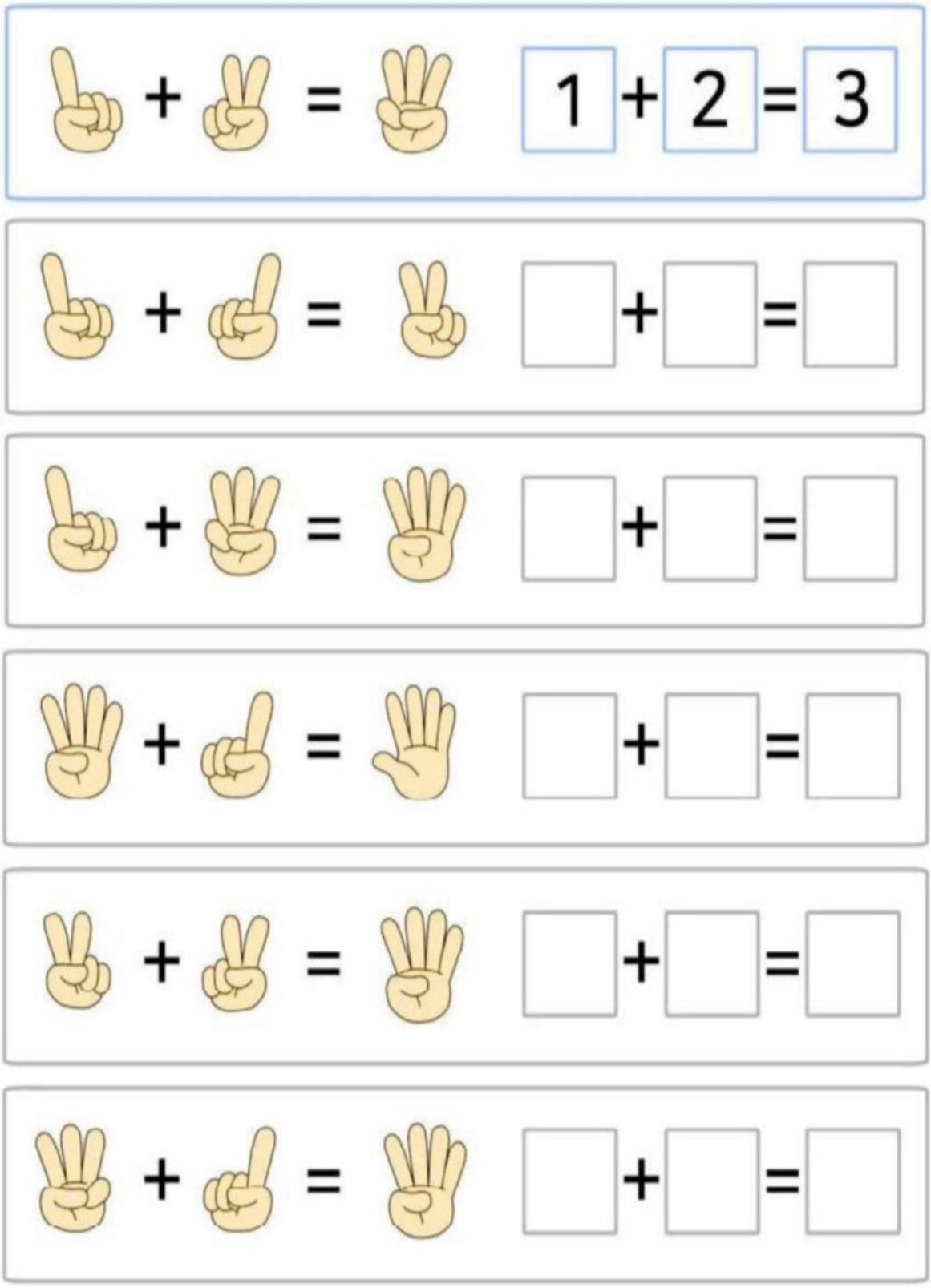

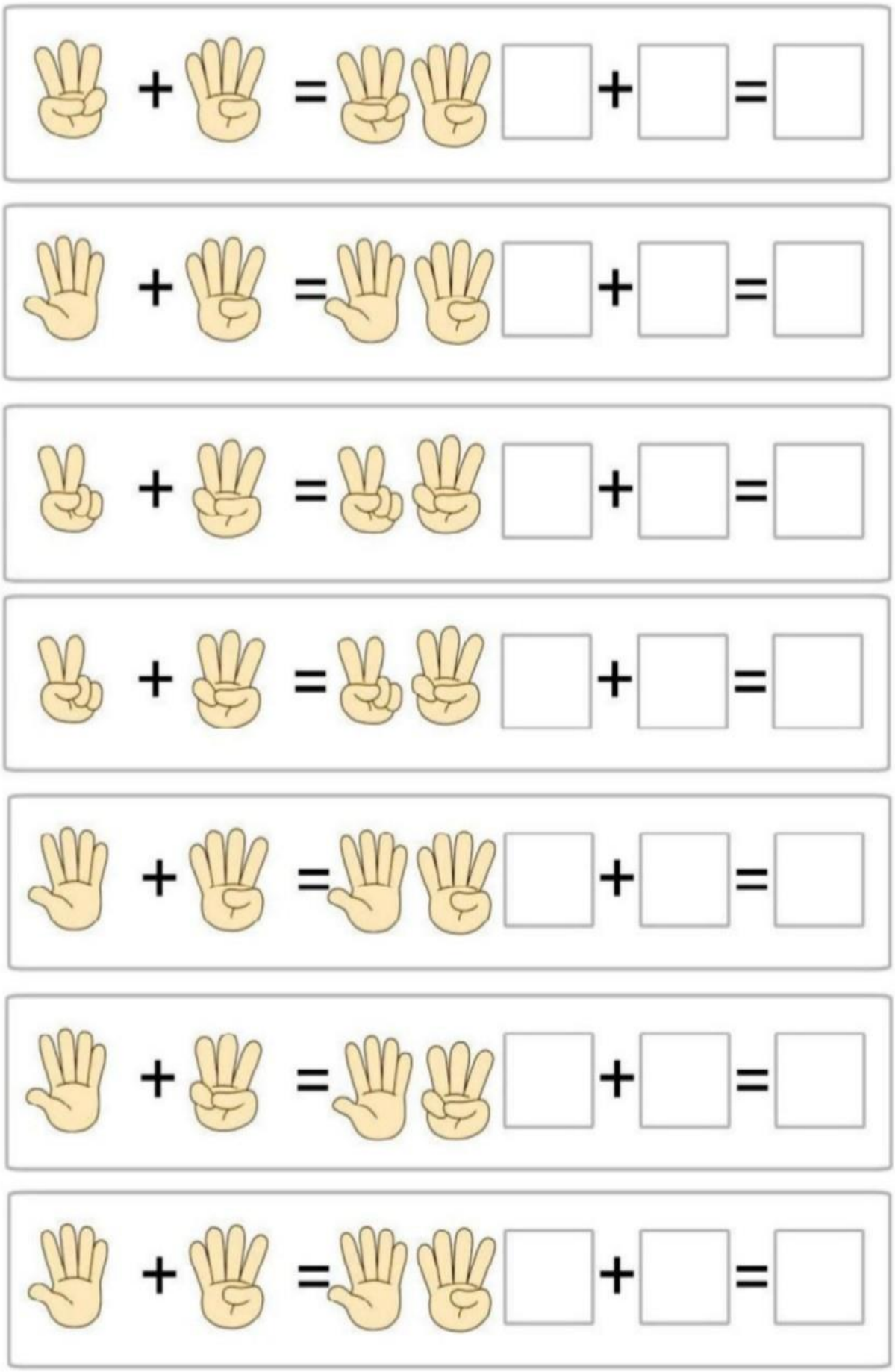

Bé hãy thực hiện phép tính sau theo hàng ngang nhé!