TRƯỜNG MẦM NON THẠCH BÀN
Năm học: 2021-2022

Lứa tuổi: 4 -5 tuổi

Bé hãy chọn số tương ứng với phương tiện giao thông ở mỗi ô nhé

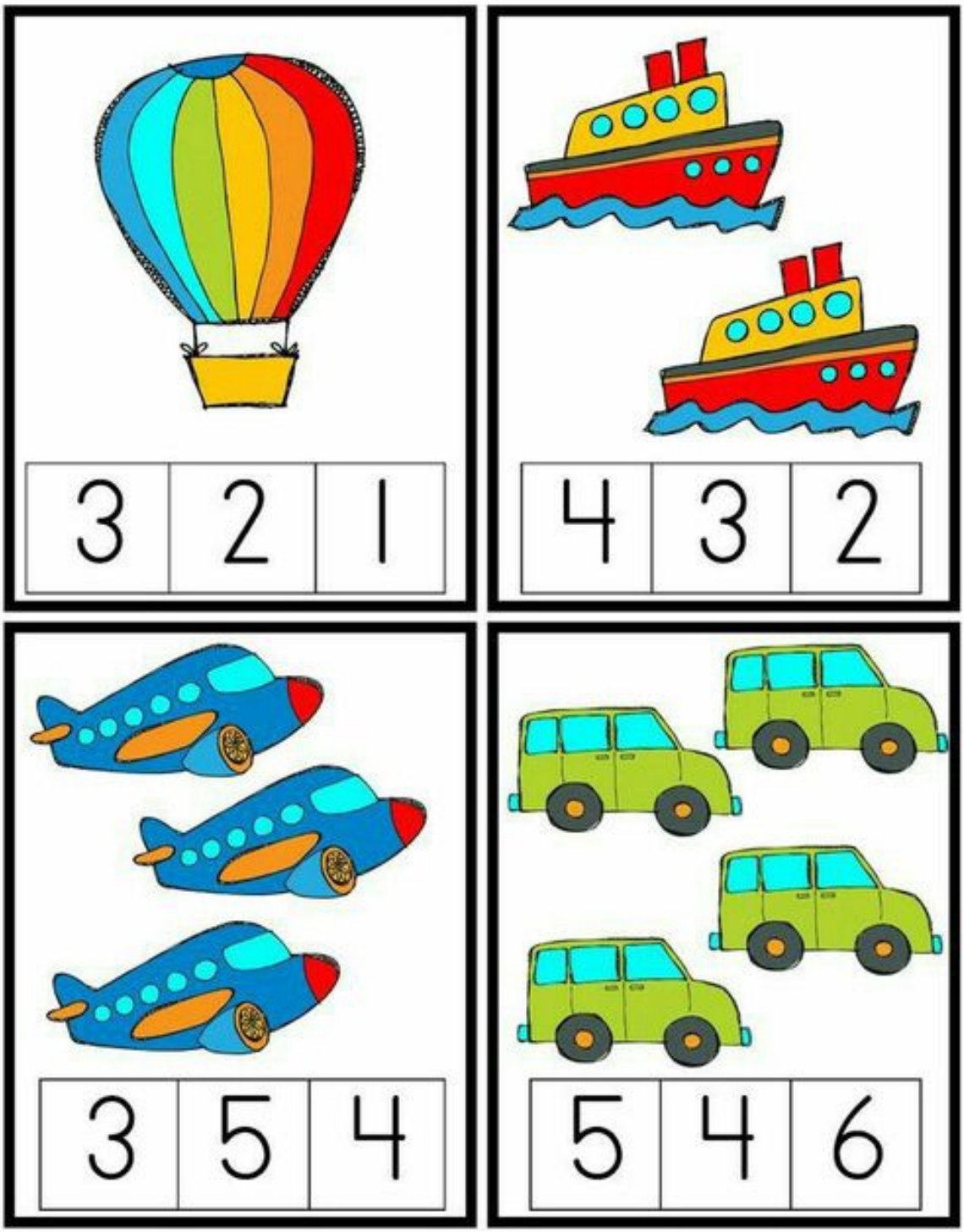

Bé hãy ấn vào link sau để làm bài nhé
https://www.liveworksheets.com/4-he1029622jn