TRƯỜNG MẦM NON THẠCH BÀN	Bài tập lớp MGL 5-6 tuổi Họ và tên:…….. Lớp :……...

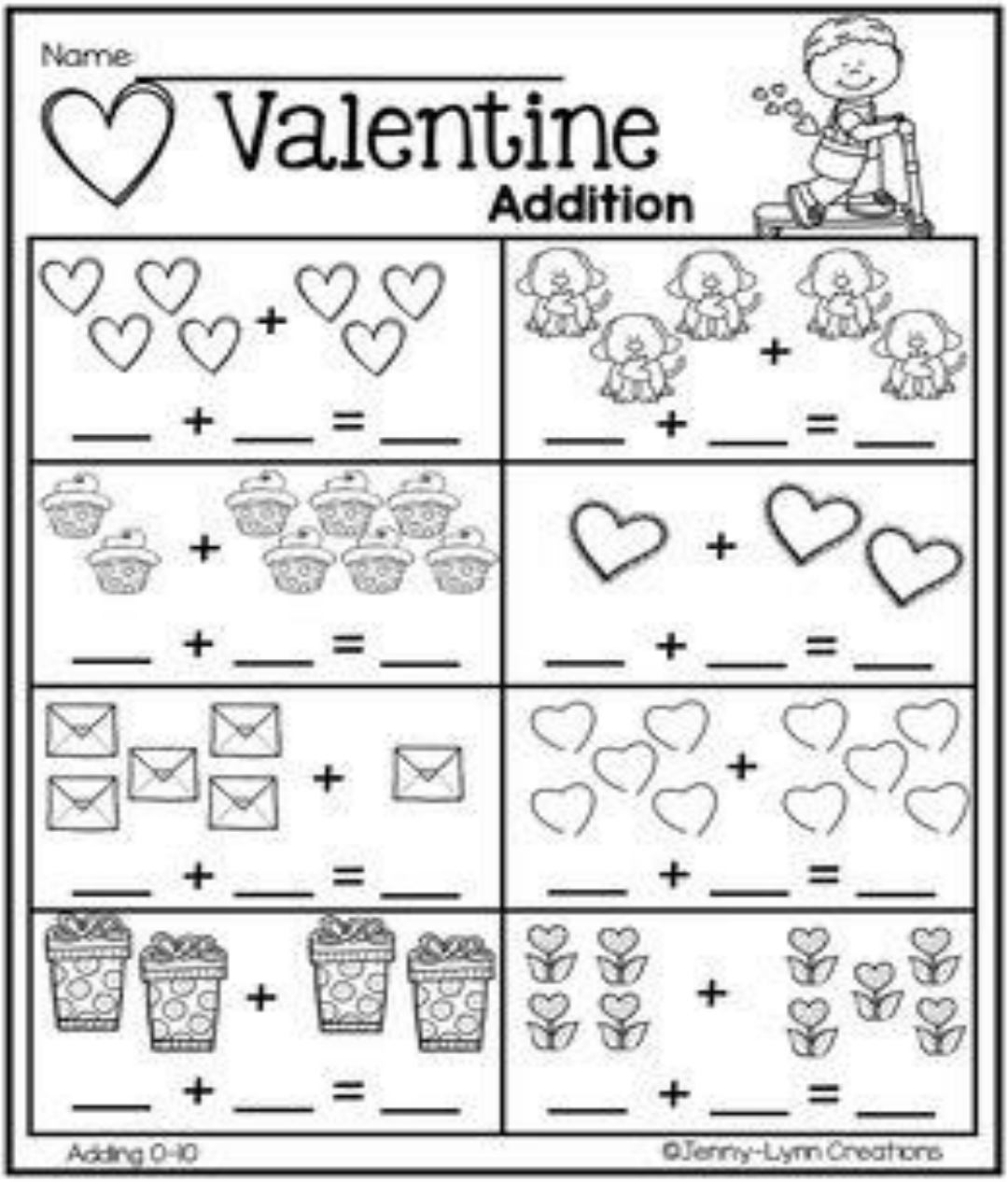

Bài tập 2 . Bé hãy thực hiện phép tính cộng dưới đây nhé

Name: _____

Winter Addition

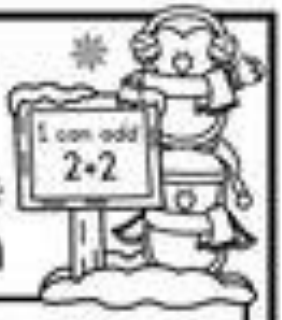

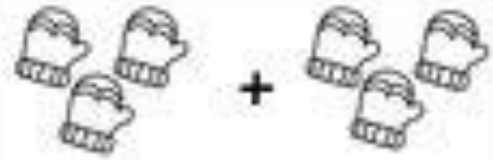

___ + ___ = ___

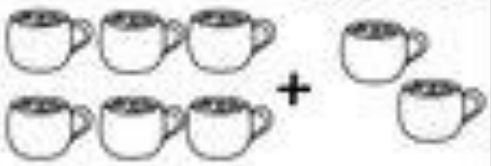

___ + ___ = ___

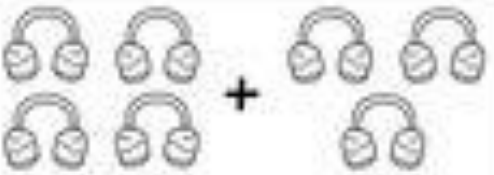

___ + ___ = ___

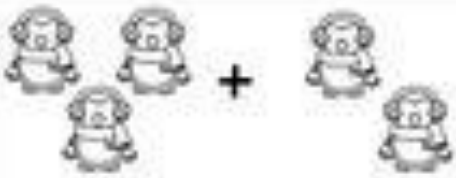

___ + ___ = ___

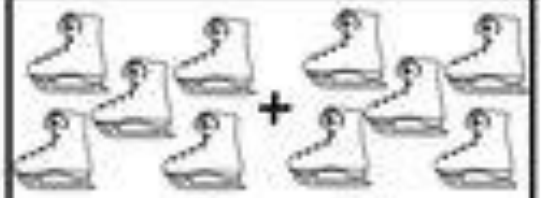

___ + ___ = ___

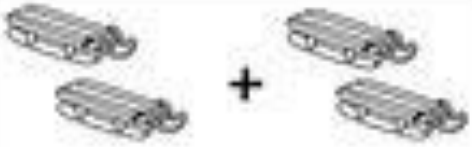

___ + ___ = ___

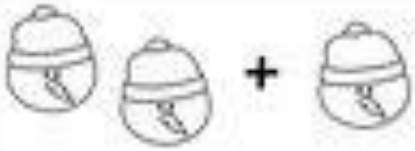

___ + ___ = ___

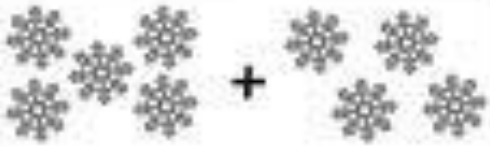

___ + ___ = ___

©Jenny-Lynn Creations