Bài 27

THỰC HÀNH ƯỚC LƯỢNG VÀ ĐO ĐỘ DÀI

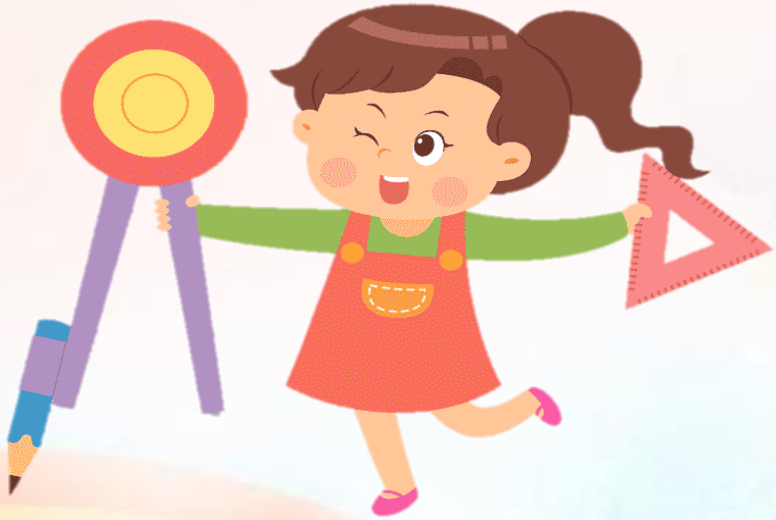

Giáo viên :

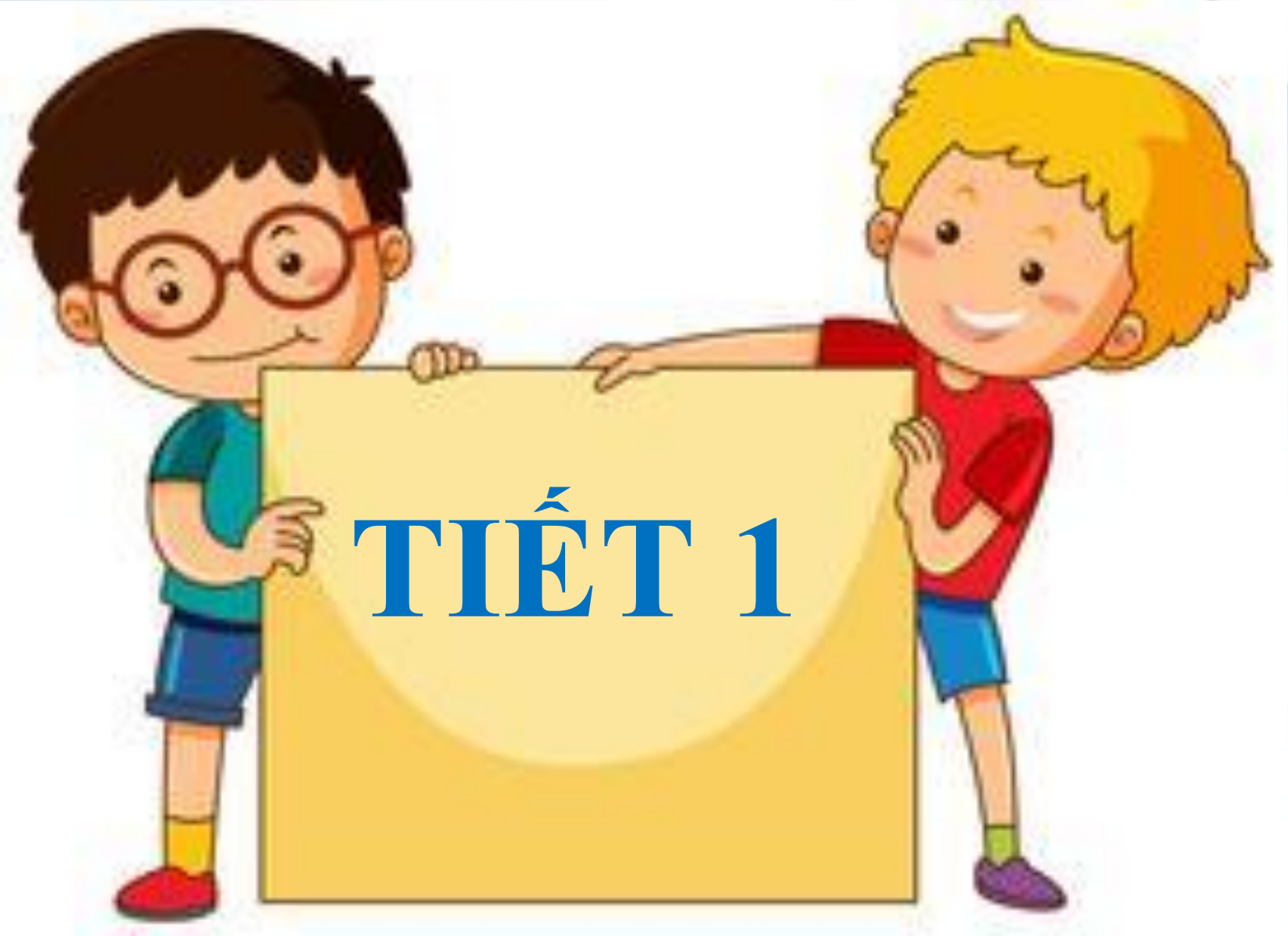

TIẾT 1

Khám phá

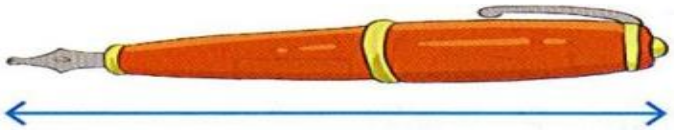

Chọn số đo độ dài phù hợp với mỗi đồ vật.

35 cm

12 cm ✓

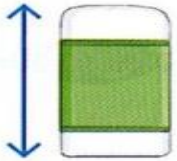

4 cm ✓

3 gang tay

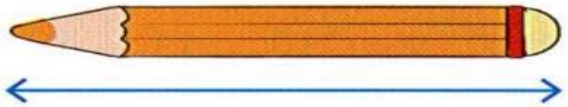

30 cm

1 gang tay ✓

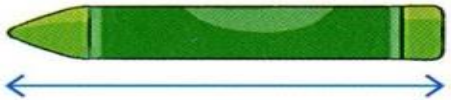

20 cm

8 cm ✓

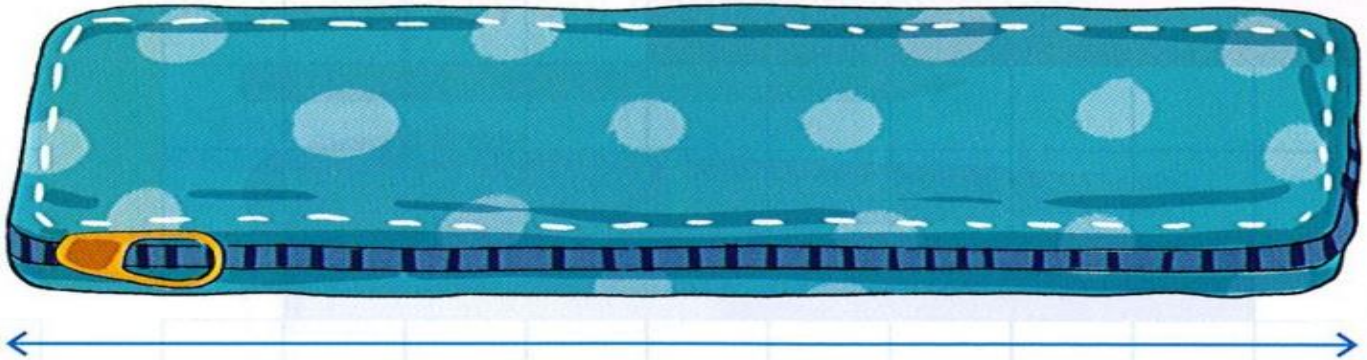

5 gang tay

25 cm ✓

hoạt động

1 Số ?

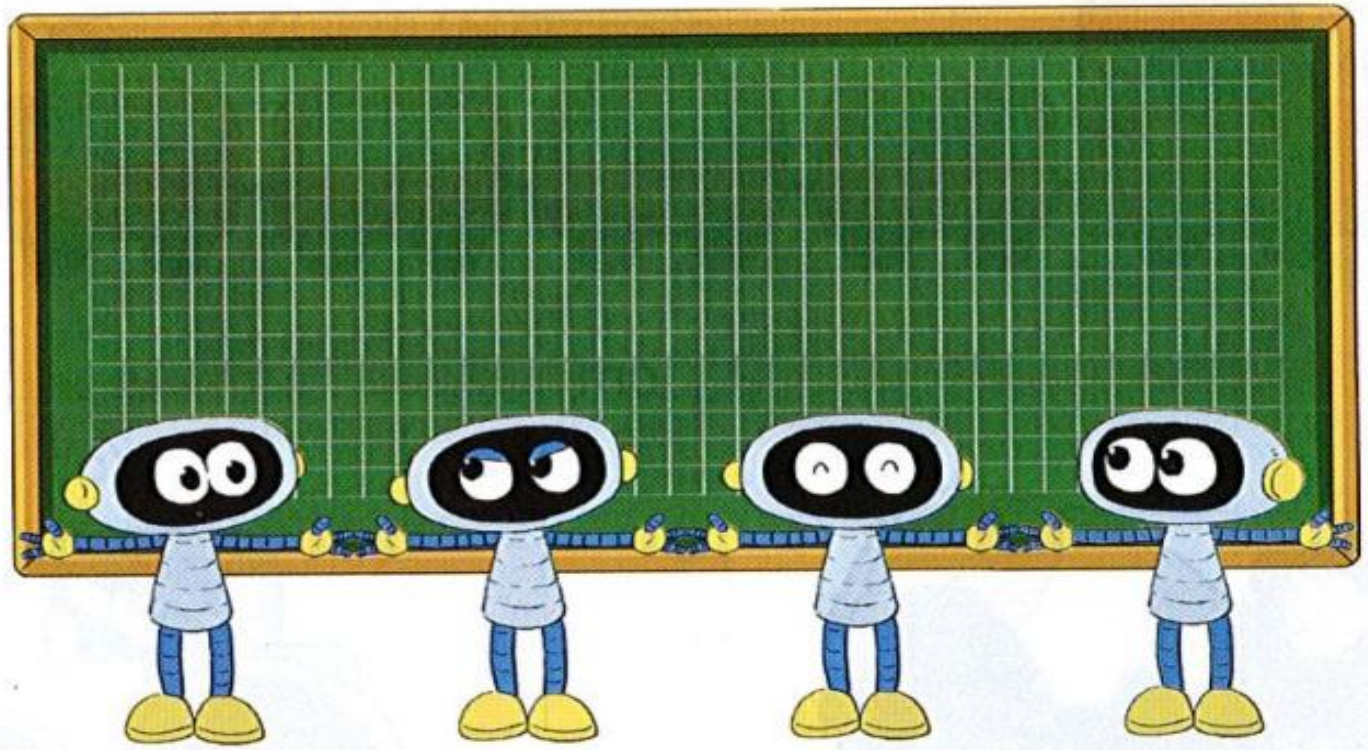

Bảng dài khoảng 4 sải tay.

Đo chiều dài bảng lớp em bằng sải tay.

Bảng lớp em dài khoảng **?** sải tay.

hoạt động

2 Số ?

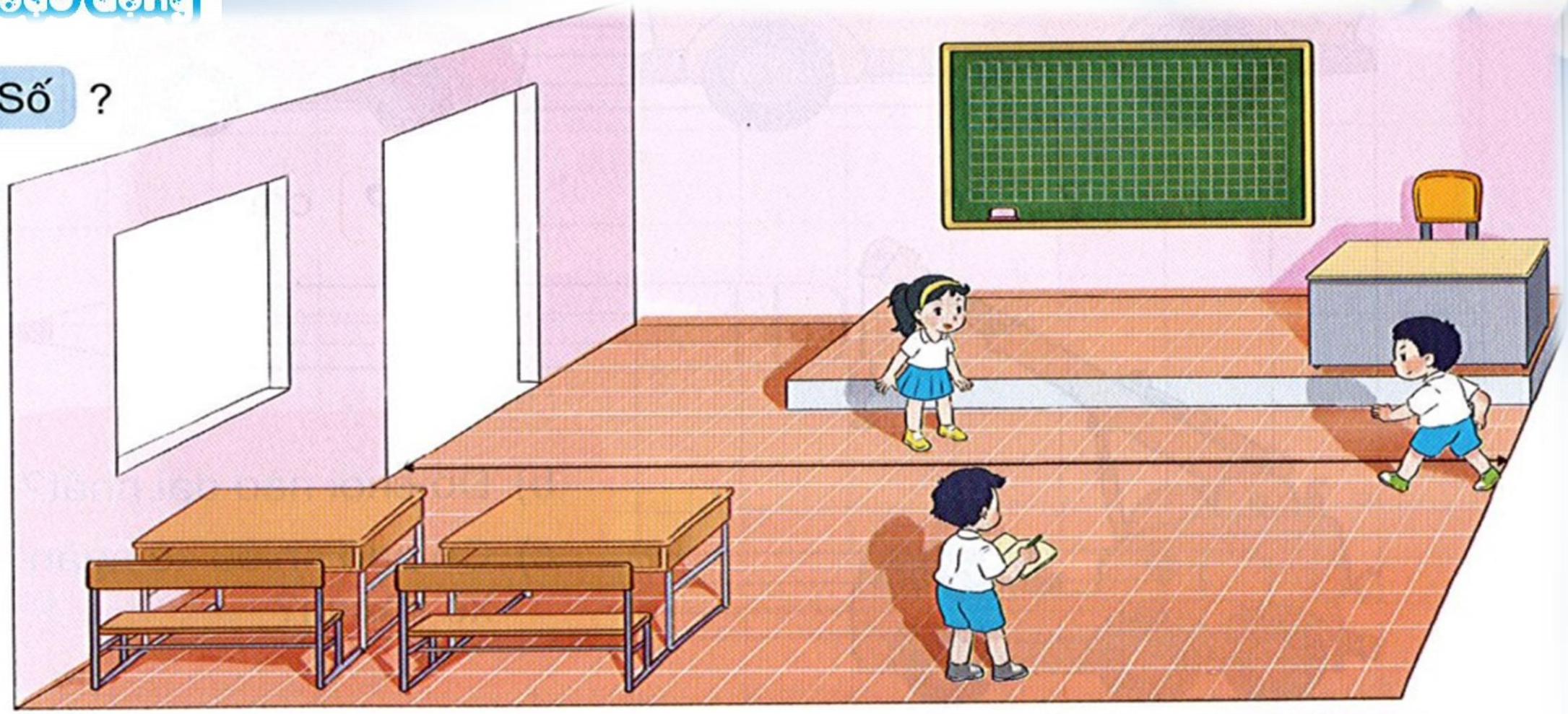

Đo độ dài phòng học lớp em bằng bước chân.

Phòng học lớp em dài khoảng **?** bước chân.

TIẾT 2

LUYỆN TẬP

luyện tập

1 a) Nêu độ dài của mỗi xe đồ chơi.

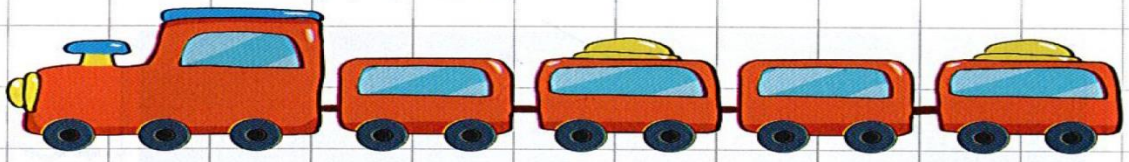

? cm

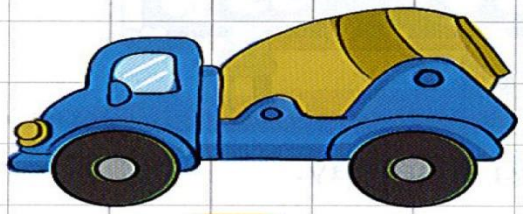

? cm

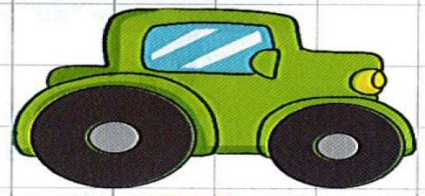

? cm

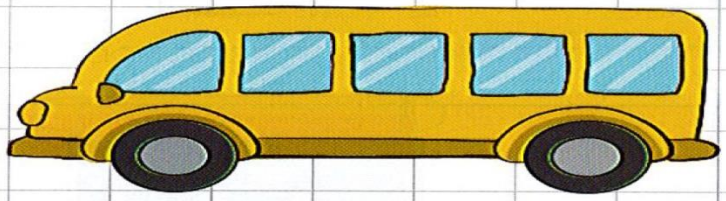

? cm

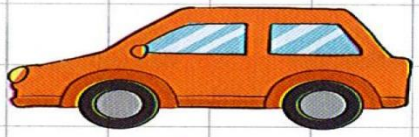

? cm

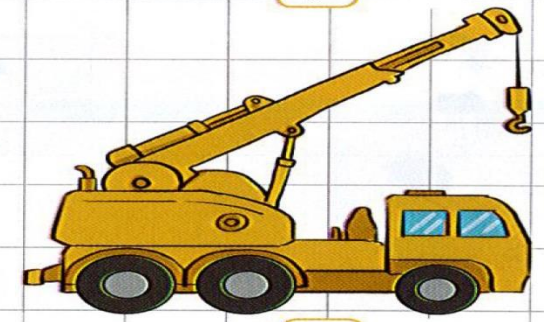

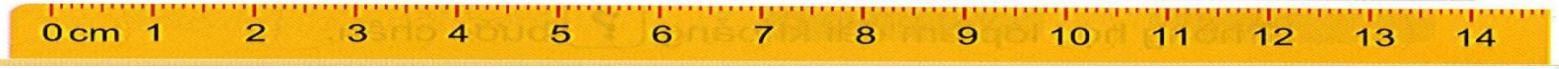

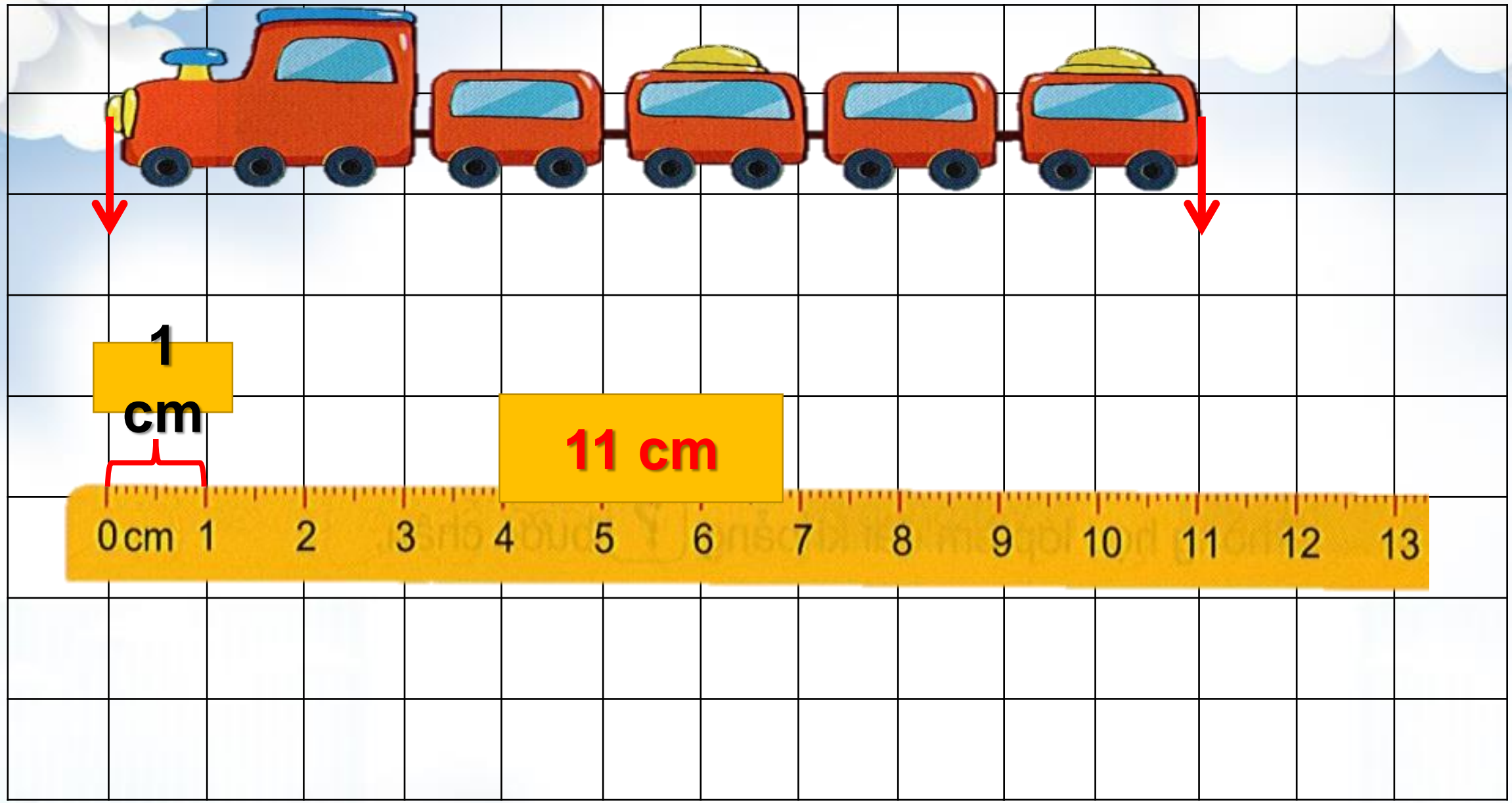

? cm

b) Đồ chơi nào dài nhất?

c) Có bao nhiêu xe ngắn hơn xe khách?

1 cm
11 cm
0cm 1 2 3 4 5 6 7 8 9 10 11 12 13

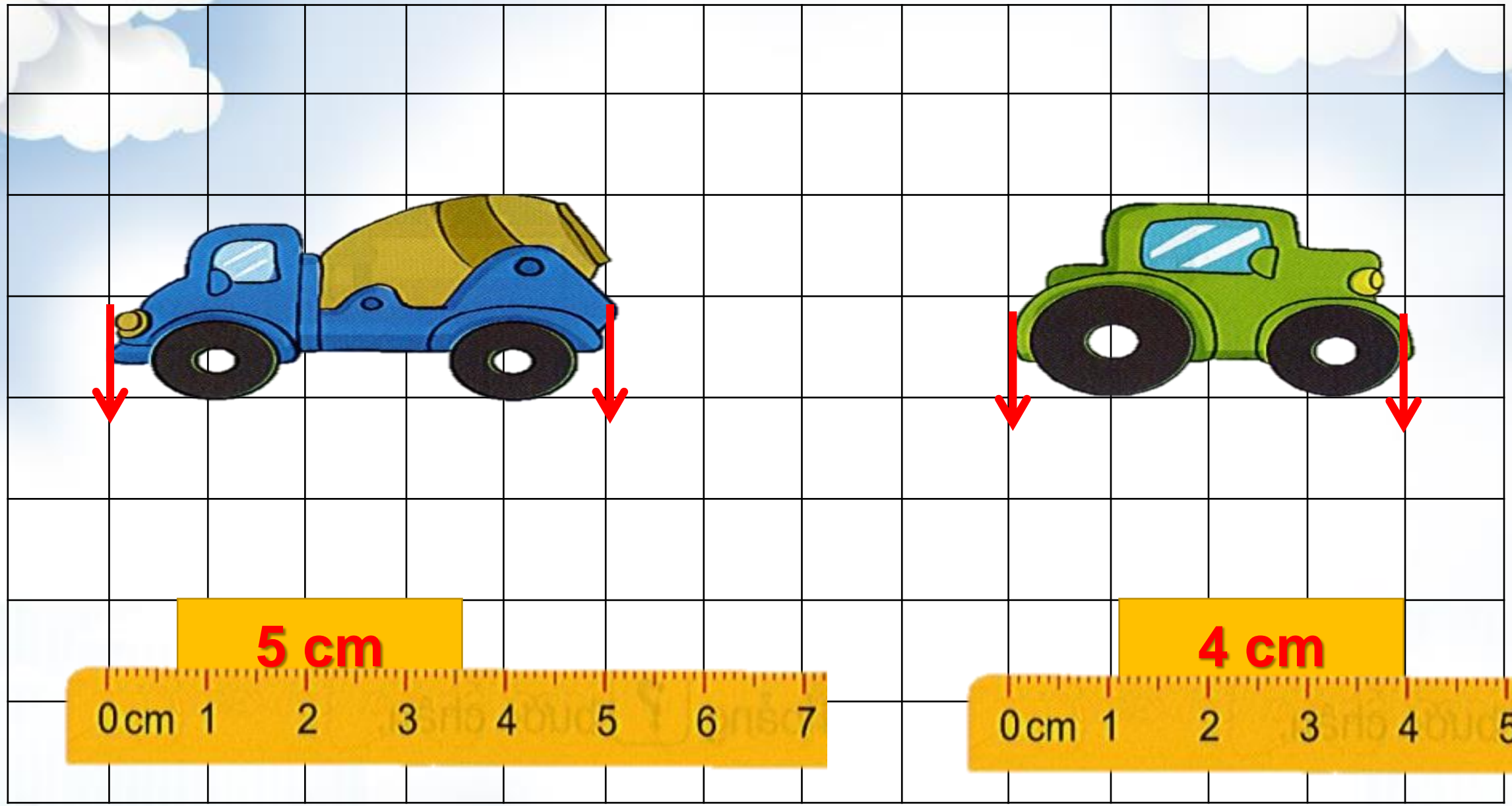
5 cm
0cm 1 2 3 4 5 6 7
4 cm
0cm 1 2 3 4 5 6

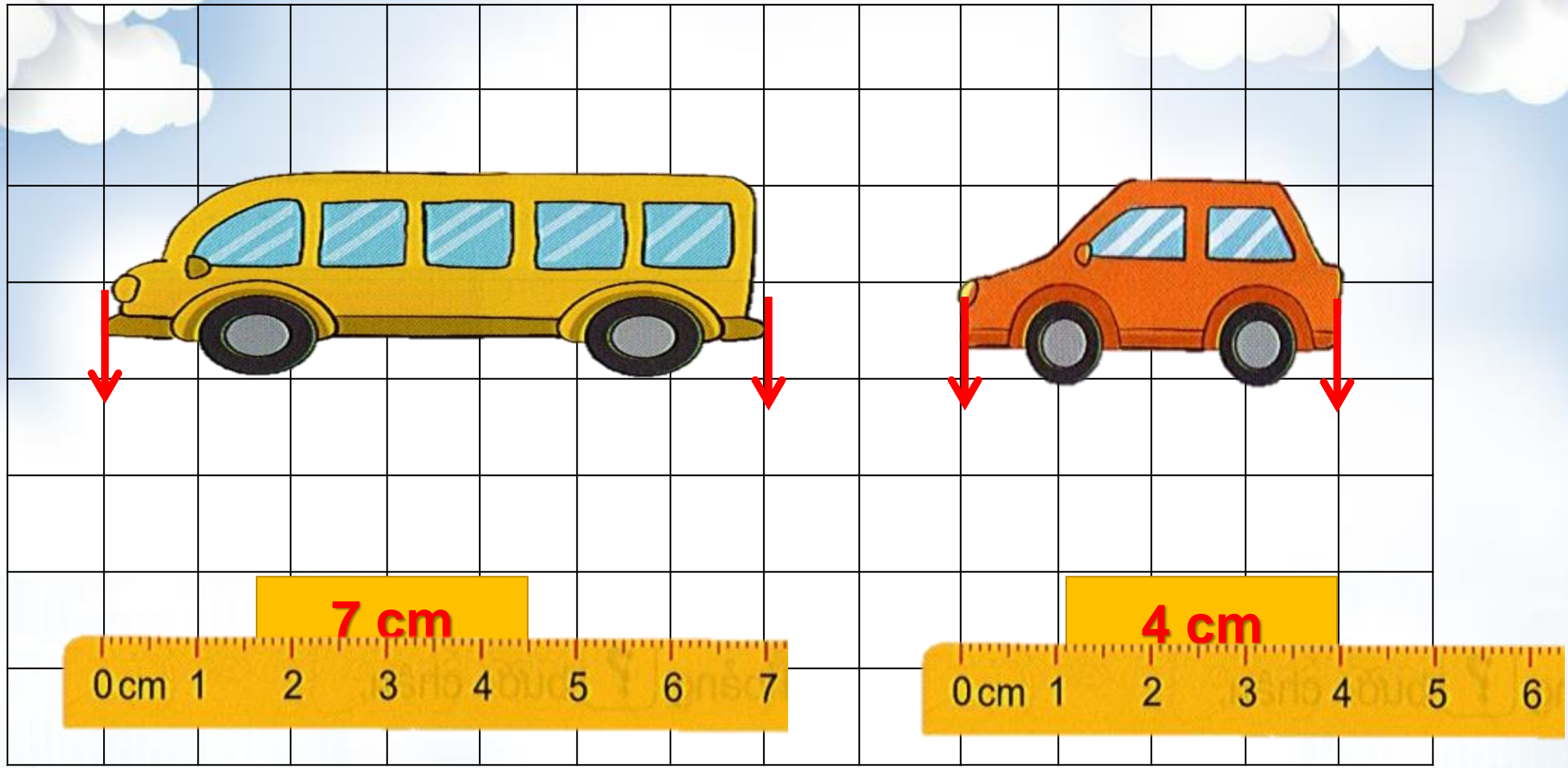
7 cm
0cm 1 2 3 4 5 6 7
4 cm
0cm 1 2 3 4 5 6

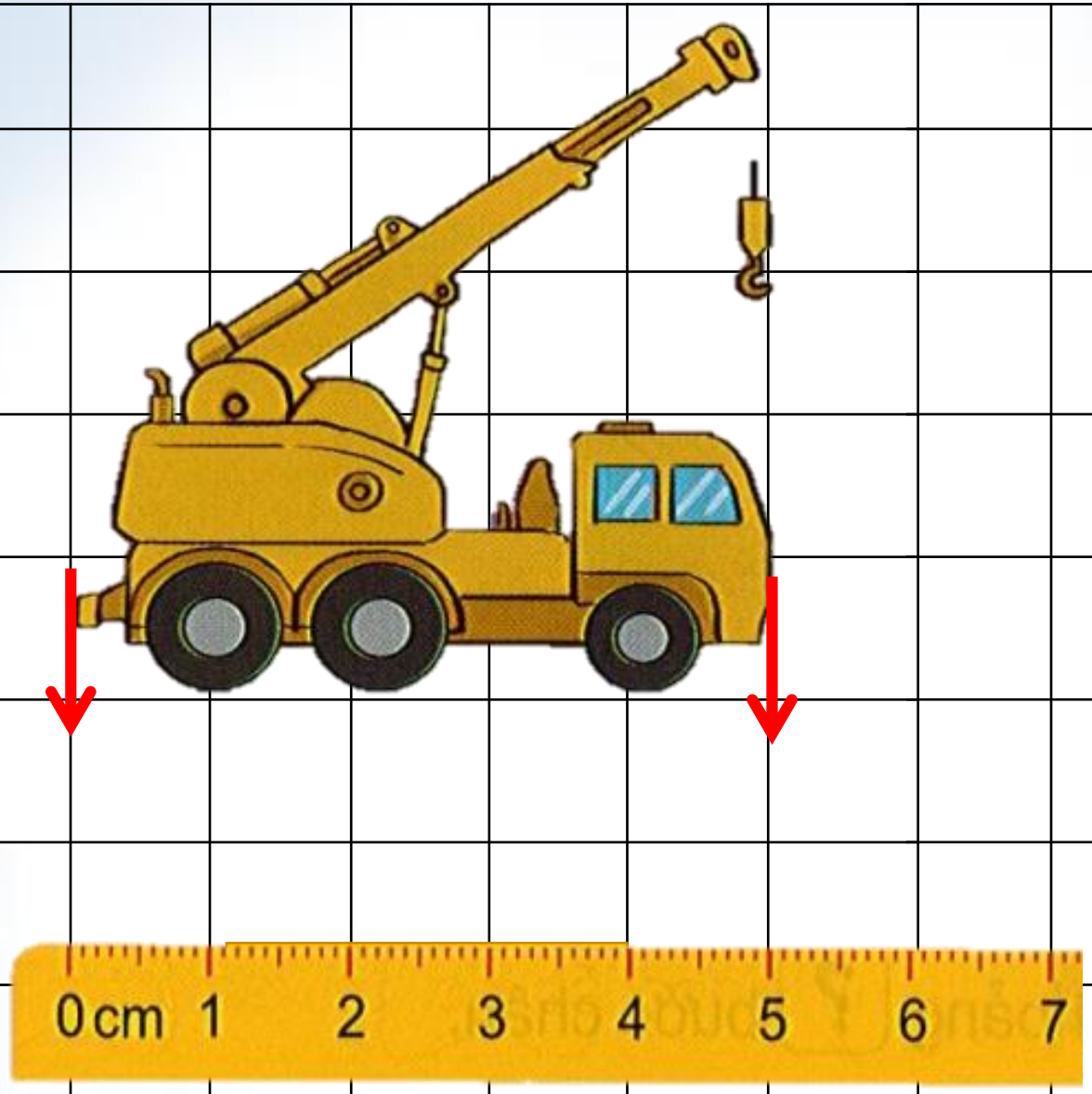
0 cm 1 2 3 4 5 6 7

Đồ chơi nào dài nhất ?

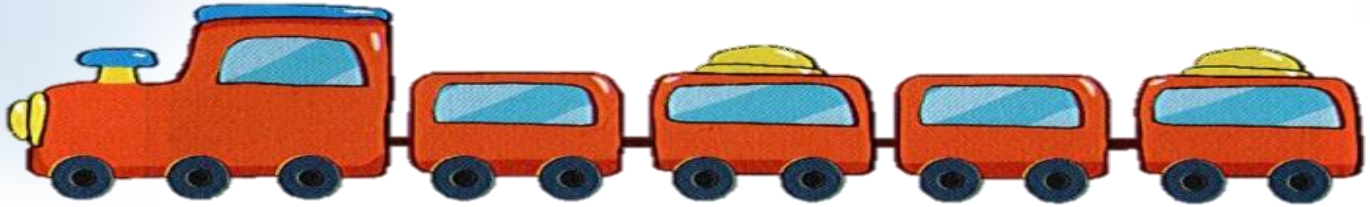

11 cm ✓

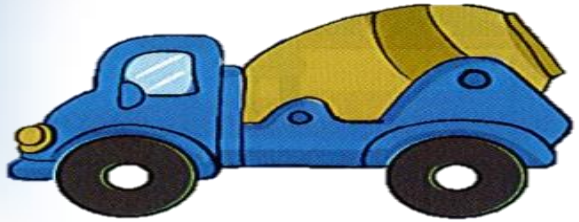

5 cm ☐

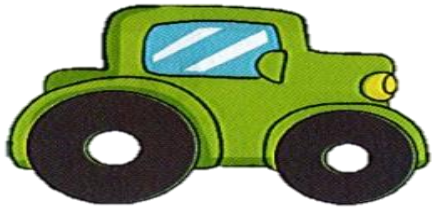

4 cm ☐

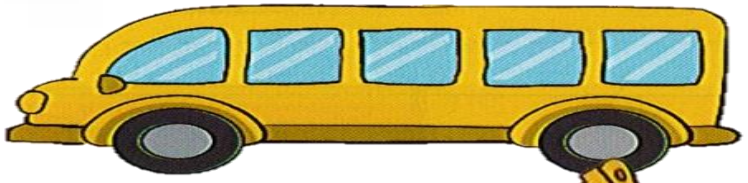

7 cm ☐

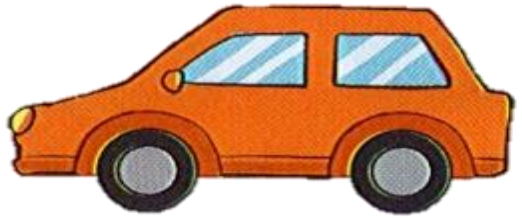

4 cm ☐

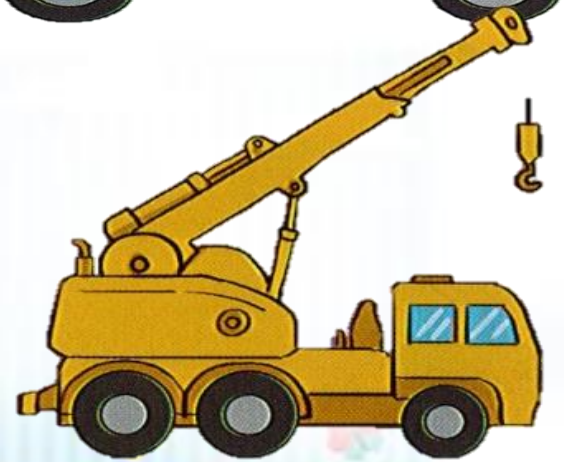

5 cm ☐

Có bao nhiêu xe ngắn hơn xe khách ?

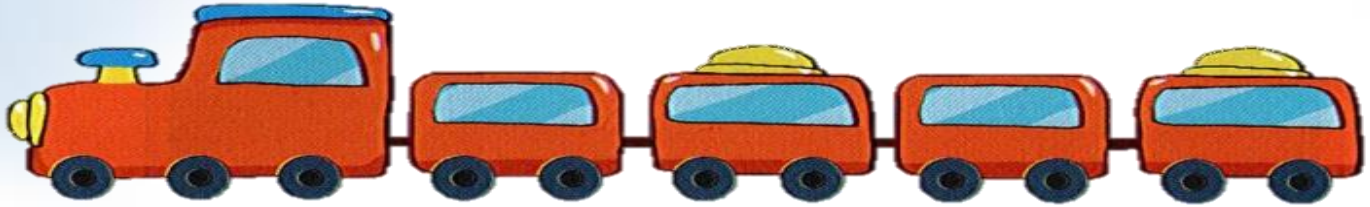

11 cm

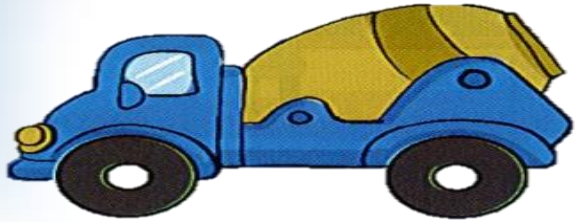

5 cm ✓

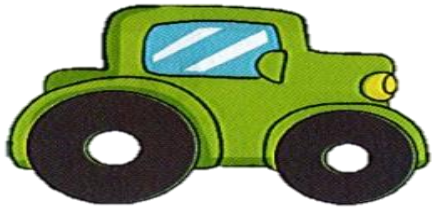

4 cm ✓

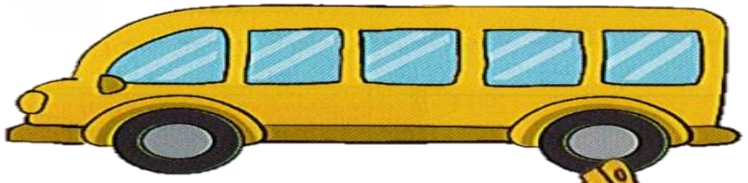

7 cm

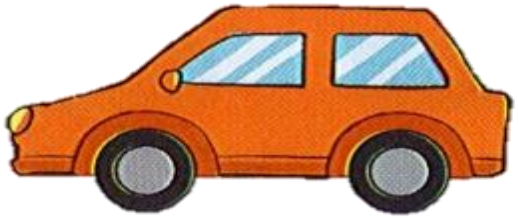

4 cm ✓

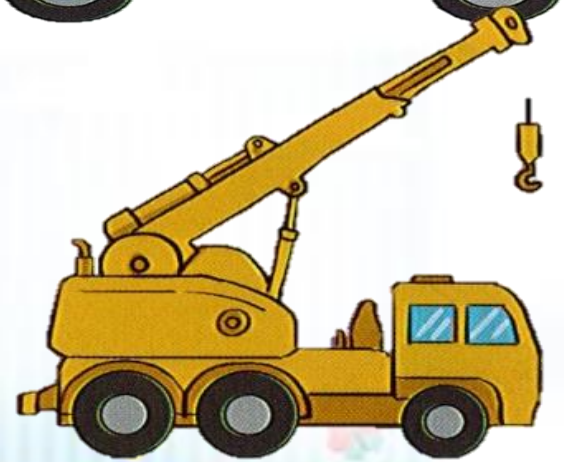

5 cm ✓

Đồ vật nào dài nhất ?

a)

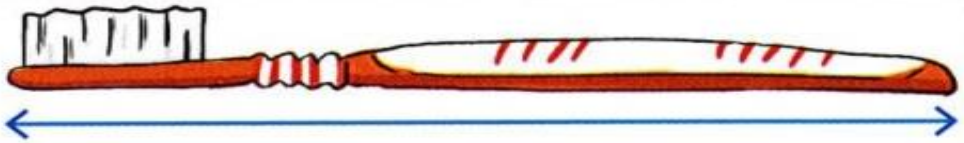

7 cm

b)

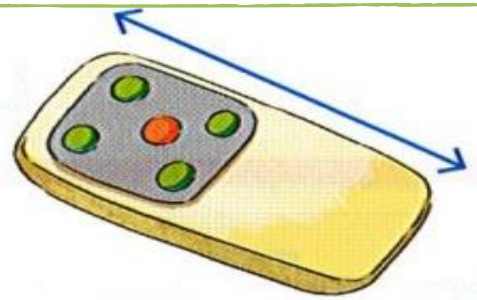

3 cm

c)

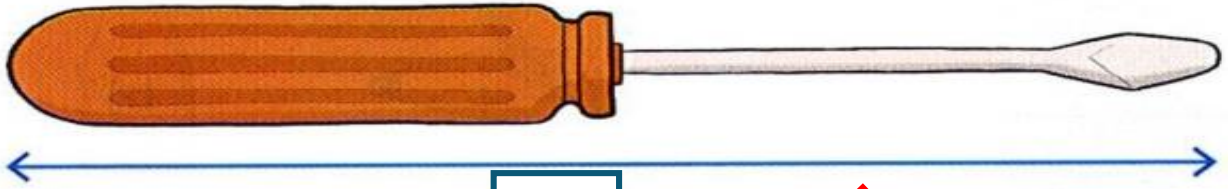

9 cm

luyện tập

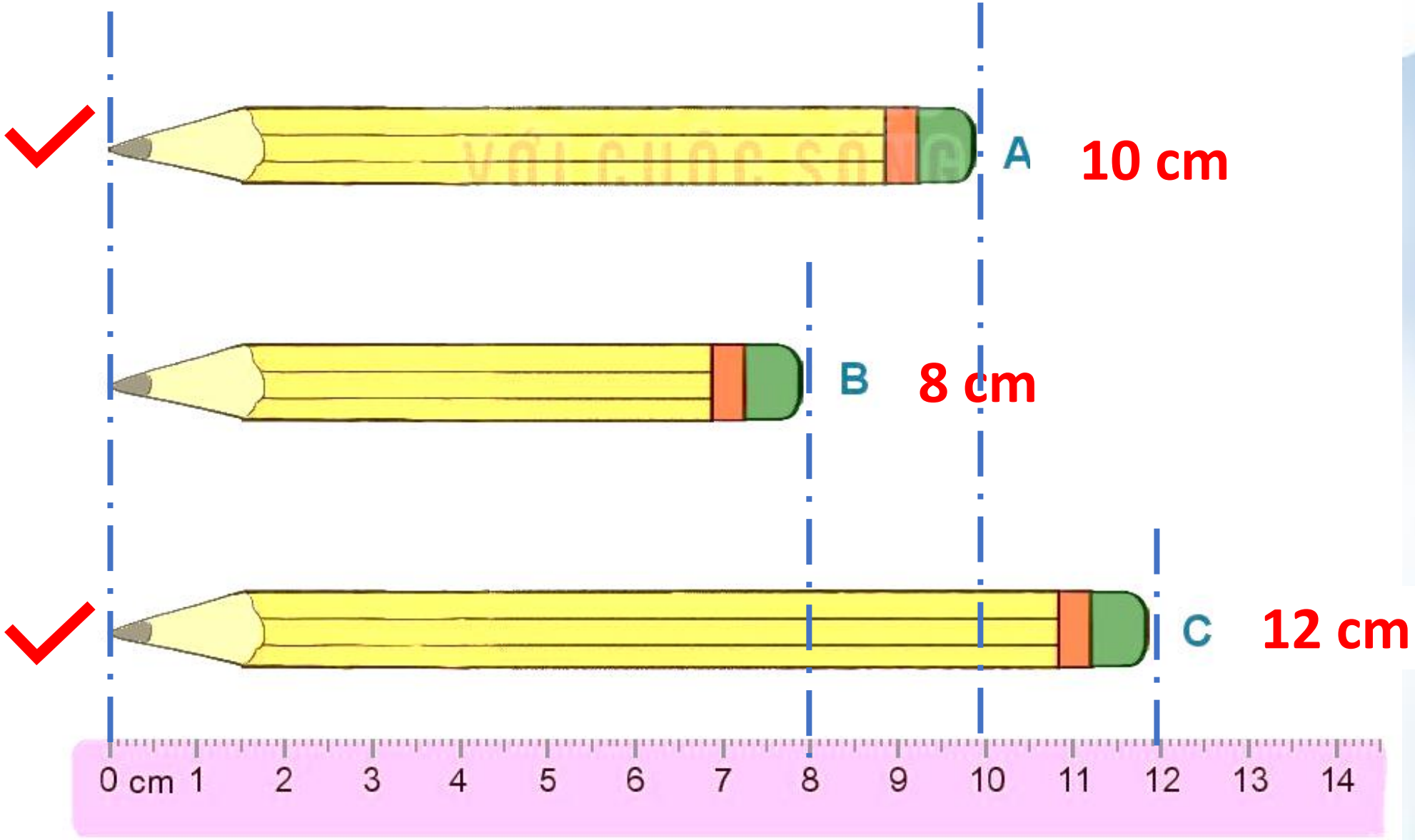

3 Bút chì nào dài hơn 8cm