TRƯỜNG MẦM NON HOA SỮA	Bài tập lớp mẫu giáo lớn 5-6 tuổi Họ và tên trẻ…….. Lớp……

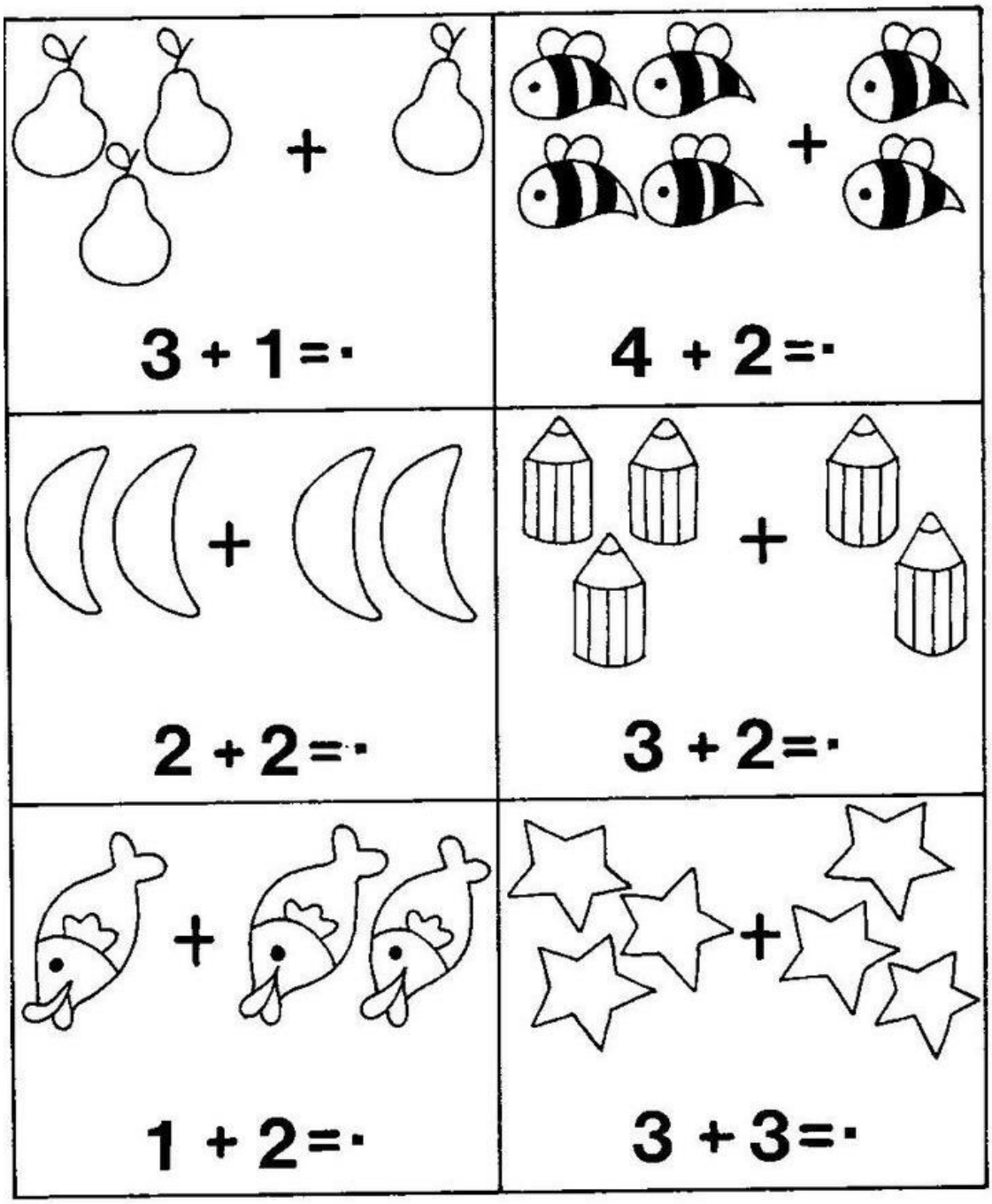

Con hãy đếm và viết chữ số phù hợp vào chỗ trống nhé!