PHÒNG GD & ĐT QUẬN LONG BIÊN TRƯỜNG MẦM NON TÂN MAI	PHIẾU BÀI TẬP Họ và tên trẻ: ..... Lớp: .....

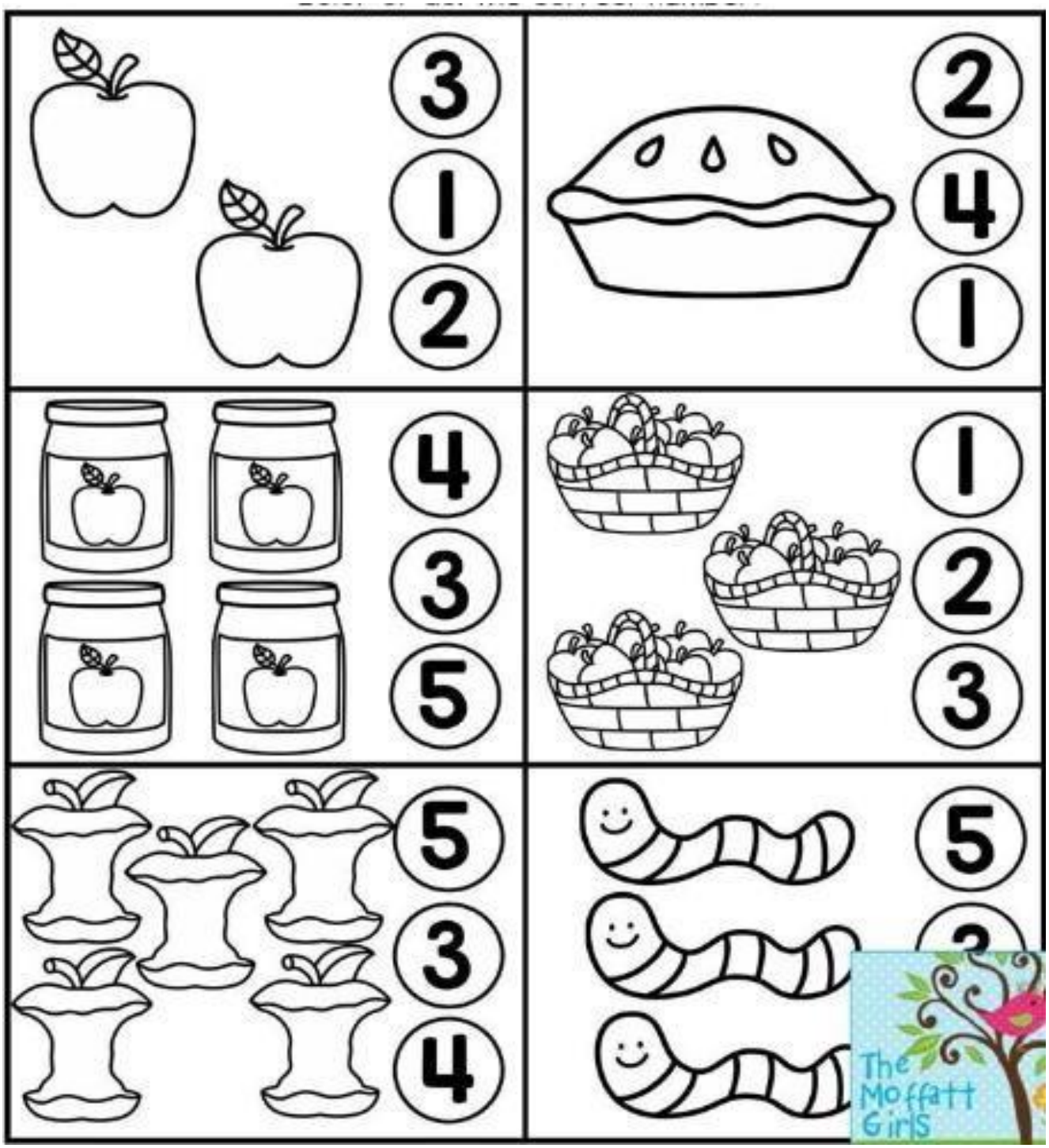

Bé đếm số đồ vật và tích vào ô tròn tương ứng nhé .